DELHI PUBLIC SCHOOL DHANBAD

CLASS 1 COMPUTER ASSIGNMENT OCTOBER 23

Name -_____.

Class /Sec - _____.

1)Cross the wrong letter in each word and Rewrite the words correctly:-

Gentli - _____.

Streight - _____.

Quaue - _____.

Cere - _____.

2) Tick the correct answer and fill in the blank:-

a) We must keep our computer lab _____. (clean / dirty)

b) We should not make _____ in the computer lab. (noise/close)

c) We must keep the volume of the speakers _____.(low/high)

d) Press the keys of the keyboard _____. (gently/hardly)

3) Choose the correct option and write in the given blank:-

The <u>RIGHT</u> things to do in the computer lab:

1.

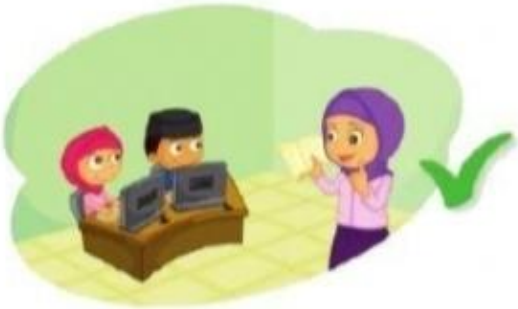

Sit _____. Wait for the teacher's instruction.

up
down
run

2.

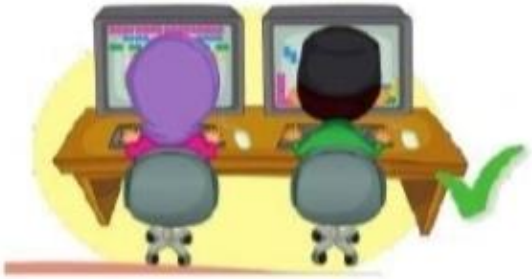

Sit properly in front of your _____.

whiteboard
television
computer

3.

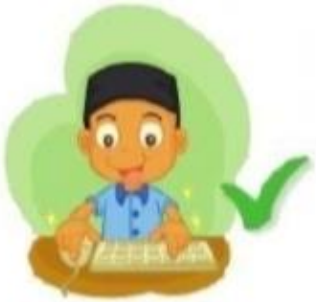

Make sure your hands are _____ and dry when you use the computer.

clean
dirty
wet

4.

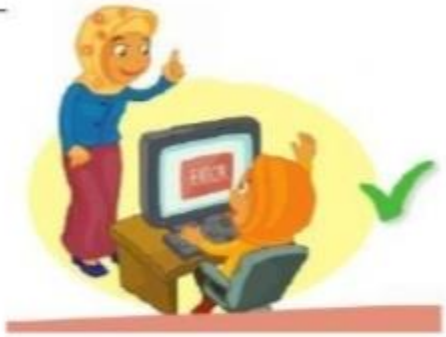

Report any problems with your computer to the

_____

friend

parent

teacher

5.

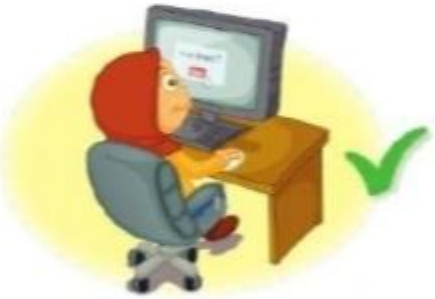

_____ down the computer properly.

Kick

Shut

Sit

6.

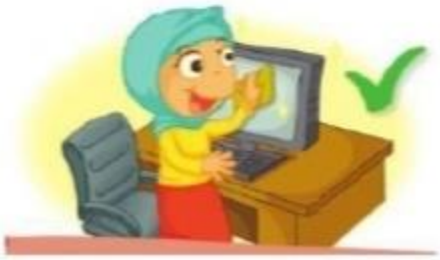

Keep the lab _____ and tidy.

clean

dry

dirty

4) Write any three lab manners that we should follow while being in the computer lab:-

1)_____.

2)_____.

3)_____.

5)

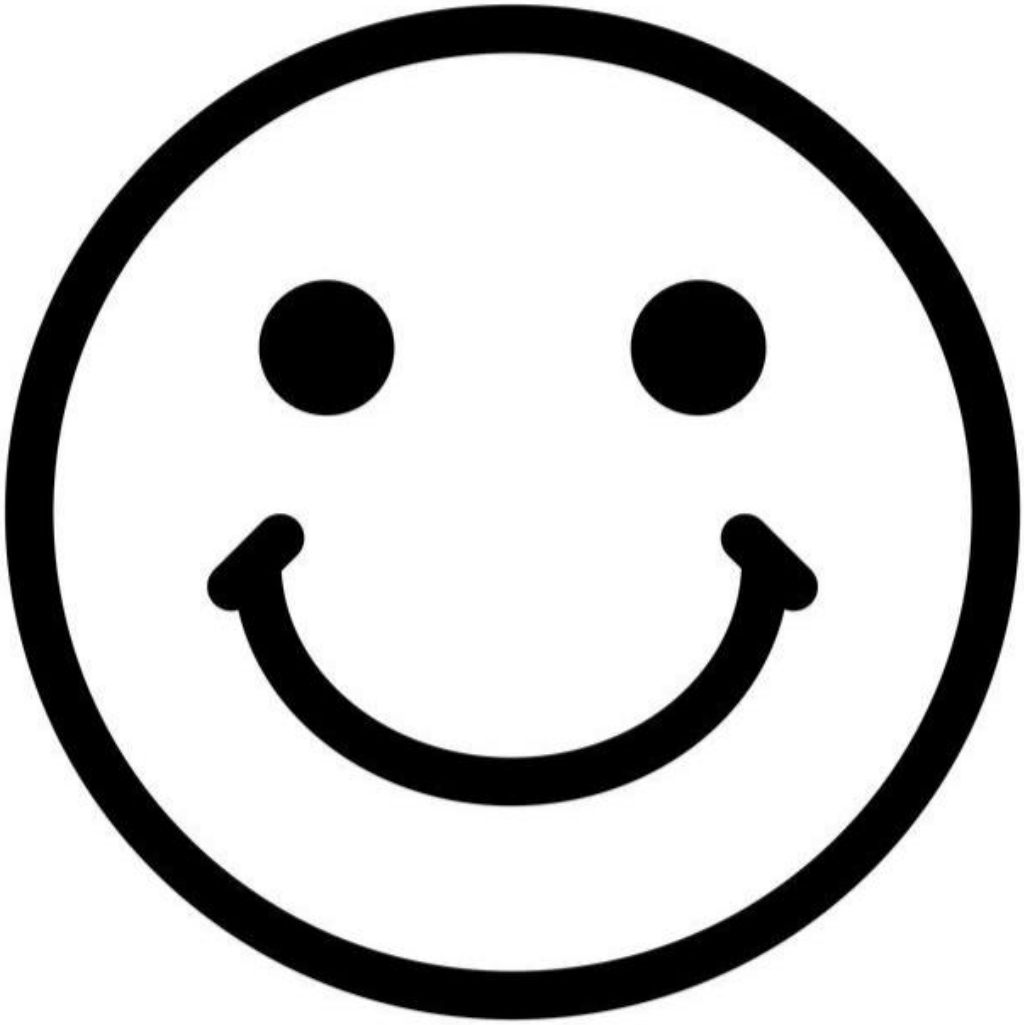

Colour the smiley of your own choice of colour:-

Delhi Public School, Dhanbad

Maths Assignment October (2023-24)

Name…….. Class-1 Sec……

Q A)

1. **There are 24 boys and 33 girls in a class. How many students are there in the class?**

	T	O
	☐	☐
	☐	☐
+	☐	☐

2. **Rahul took 52 steps. Then he took 33 more steps. How many steps did he walk in all?**

	T	O
	☐	☐
+	☐	☐
	☐	☐

3. **Rani and Reena have a piggy bank. Rani puts Rs 40 and Reena puts Rs 55in the piggy bank. How much money they have in their piggy bank?**

	T	O
	☐	☐
+	☐	☐
	☐	☐

4. **Susan has 28 pencils. She gave 18 to Tanya. How many pencils were left?**

	T	O
	☐	☐
–	☐	☐
	☐	☐

5. **Sam's mother bought 33 story books. He read 12 of them in the first week. How many books are yet to be read by Sam?**

	T	O
	☐	☐
–	☐	☐
	☐	☐

6. **Marry has 48 cupcakes. She ate 13 of them. How many cupcakes are left with her?**

	T	O
	☐	☐
–	☐	☐
	☐	☐

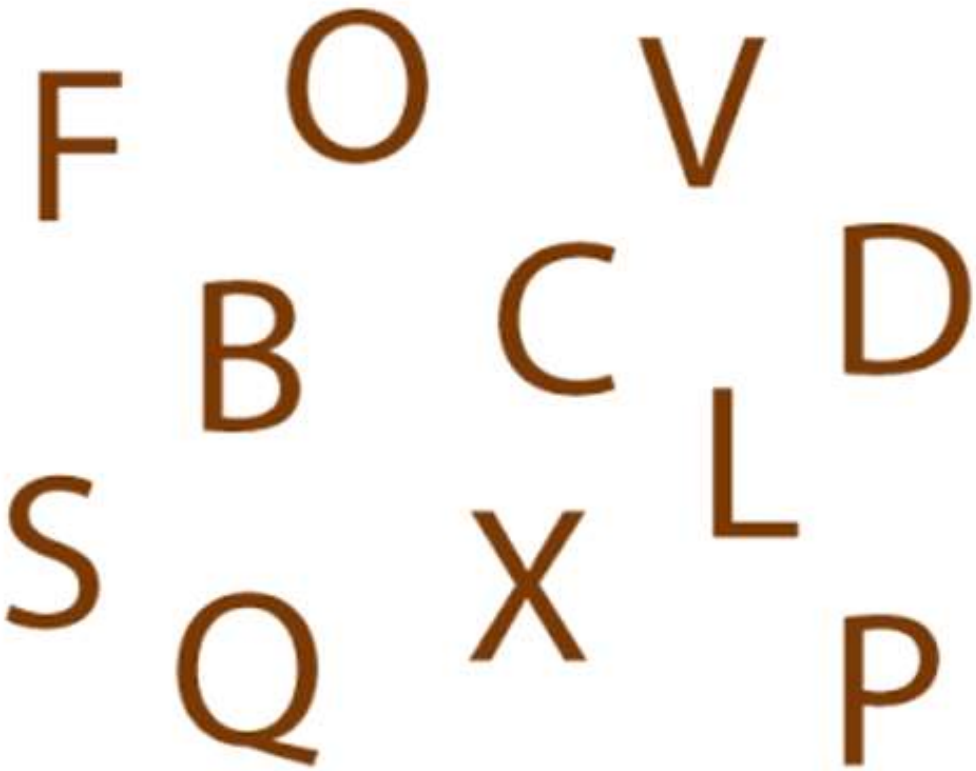

Q B) Look at the following letters and answer the questions.

Which of the above letters are made of:

a) Straight lines only? _____

b) Curves only? _____

c) Both straight lines and curves? _____

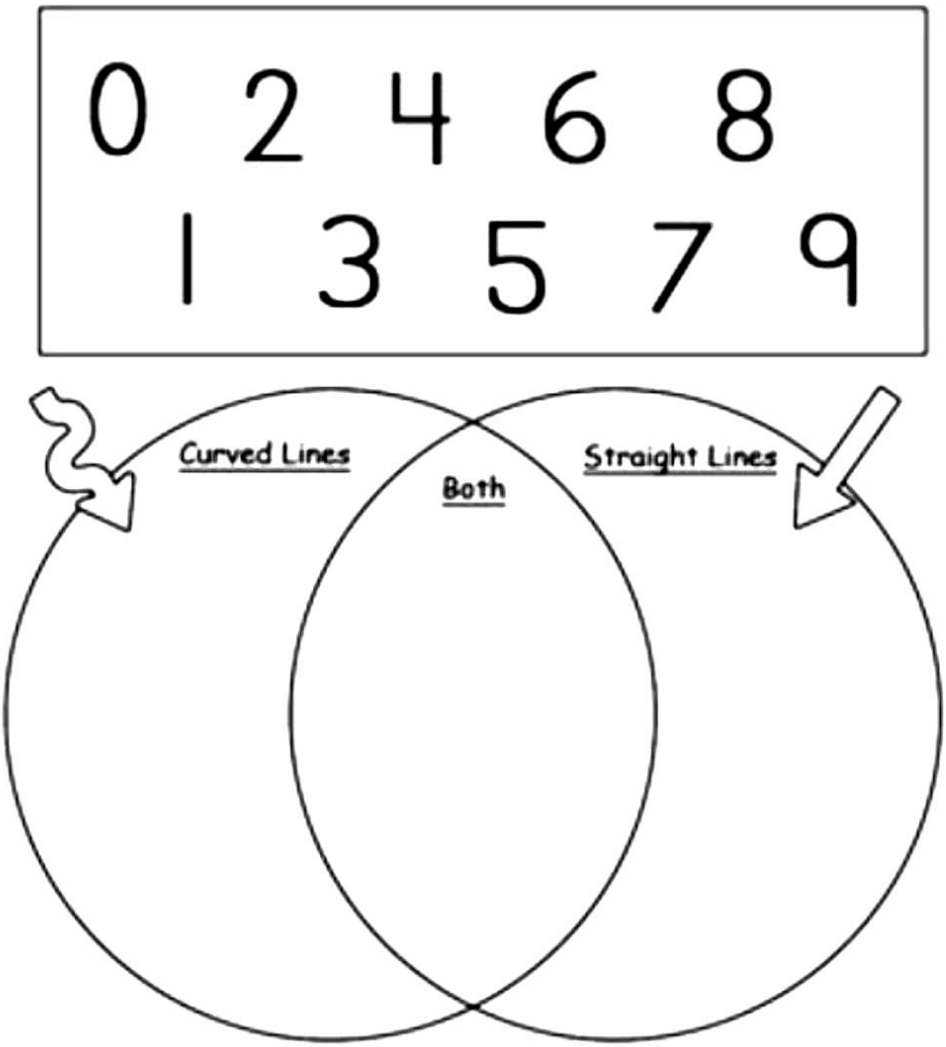

Q C) **Write down each number in appropriate space given below.**

Q D) **Mixed Tables**

a) 2 X 6 =	e) 4 x 4 =	i) 6 x 3 =	m) 8 x 8 =
b) 2 x 9 =	f) 4 x 7 =	j) 6 x 8 =	n) 8 x 3 =
c) 3 x 7 =	g) 5 x 9 =	k) 7 x 8 =	o) 5 x 5 =
d) 3 x 4 =	h) 5 x 6 =	l) 7 x 5 =	p) 6 x 4 =

Q E) Count and colour the shapes.

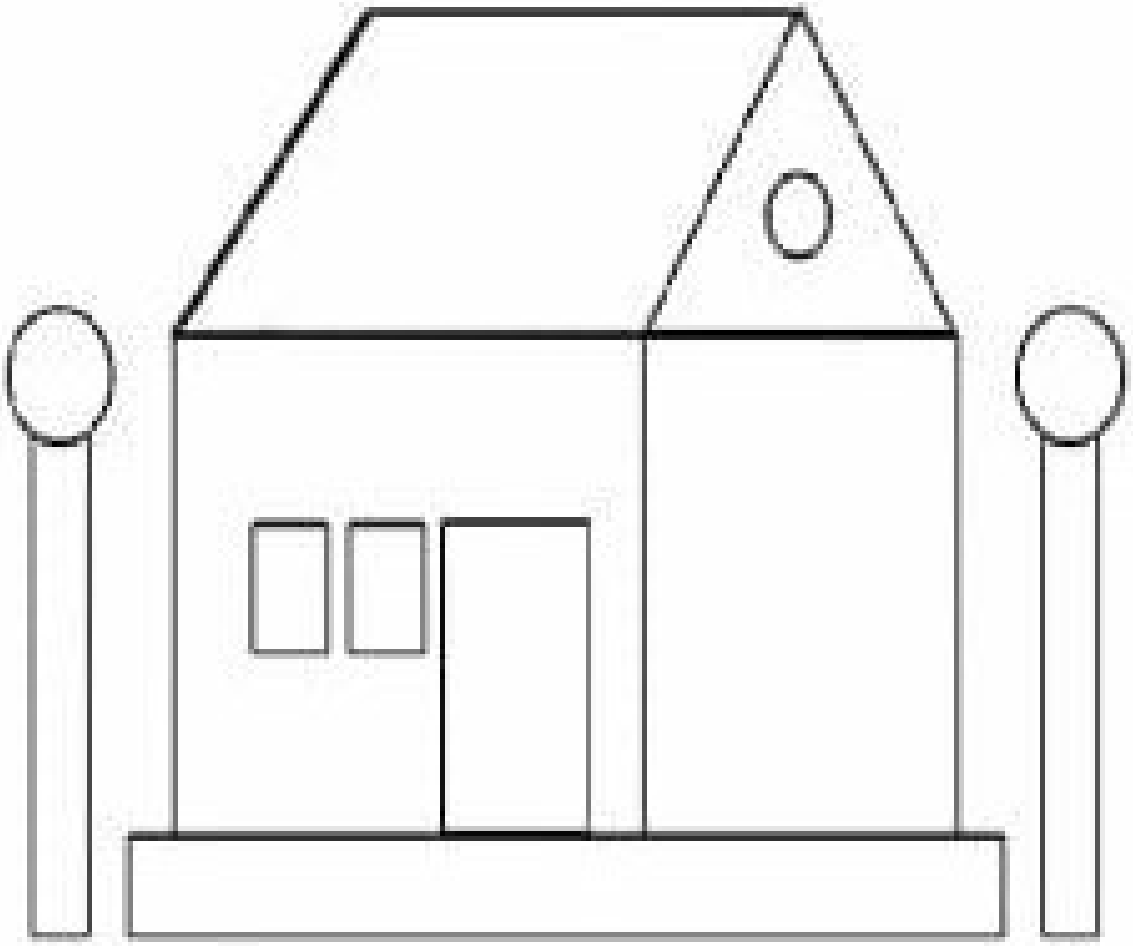

How many

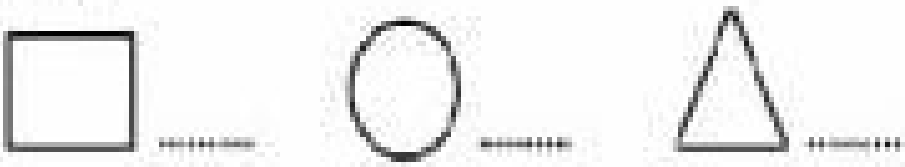

DELHI PUBLIC SCHOOL, DHANBAD
ENGLISH ASSIGNMENT (OCTOBER,2023)
CLASS 1

NAME: _____

ROLL: _____

Q. Fill in the blanks with correct pronoun.

1. _____ are engineers. (He, They)
2. _____ is a teacher. (It, She)
3. _____ is an apple. (It, She)
4. _____ is rainy day. (It, They)
5. _____ is a doctor. (She, It)
6. _____ is my best friend. (They, He)
7. _____ is funny. (He, They)
8. _____ are animals. (He, They)

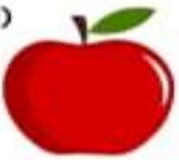

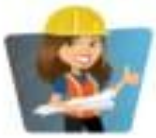

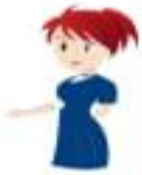

Instructions: *Fill in the blanks with the appropriate action word.*

Drinking	*Playing*	*Eating*	*Cycling*
Polishing	*Praying*	*Drawing*	*Watering*

1. Uncle is _____ his shoes.
2. The baby is _____ with blocks.
3. She is _____ milk.
4. Father is _____ the plants.
5. He is _____ his food.
6. The boy is _____ outside.
7. Sid is _____ a picture.
8. She is _____ to God.

1 Add the missing letters.

- A **f** __ **n** keeps us cool in summer. (**i** or **a**)
- I see little tiger **c** __ **bs** at the zoo. (**a** or **u**)
- Jack **ch** __ **ps** the wood for the fire. (**e** or **o**)
- Ice cream will **m** __ **lt** in the sun. (**u** or **e**)

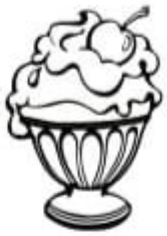

2 Unscramble the letters to name the pictures.

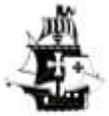

phsi

_____

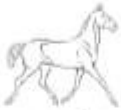

roehs

_____

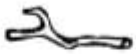

ctisk

_____

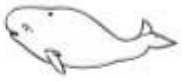

eahlw

_____

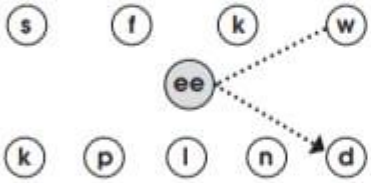

3 Make six words by joining a top and bottom letter through the (ee).

_____ _____

_____ _____

_____ _____

4 Write the rhyming words.

cake	ride	ship
m_____	s_____	wh_____
r_____	w_____	tr_____
t_____	h_____	sl_____

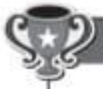

Spelling Challenge Write the first letter of each picture then spell your own word.

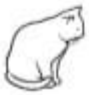

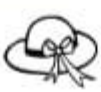

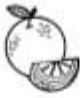

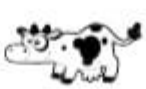

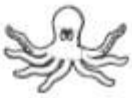

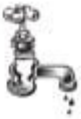

_____ _____ _____ _____ _____ _____

Delhi Public School ,Dhanbad

EVS Assignment (October)

Name_____ Class 1 Sec ____ Roll no._____

1.

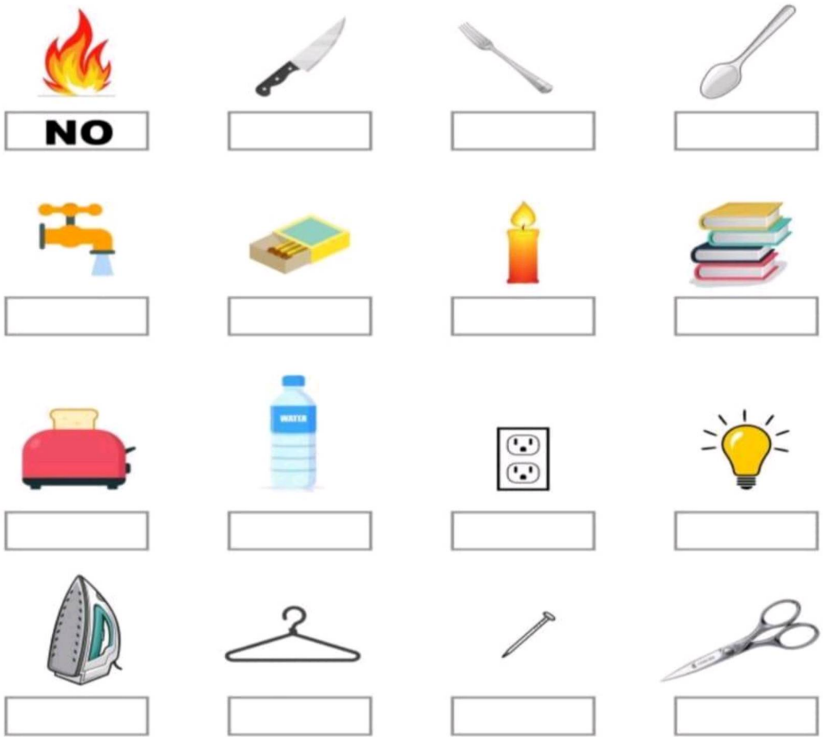

SAFE Or NOT

Write YES, if the object is safe to touch. Otherwise, write NO.

2.Fill in the blanks from the box given below.

exercise daily , brush your teeth , take bath , eat vegetables , sleep early , wash hands

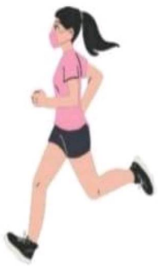

.....

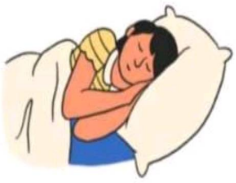

.....

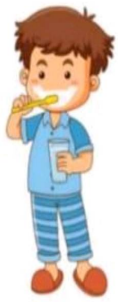

.....

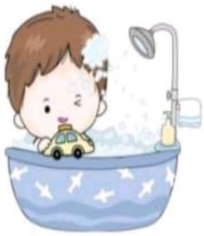

.....

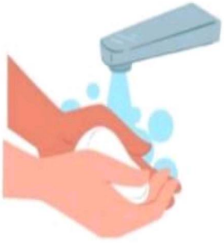

.....

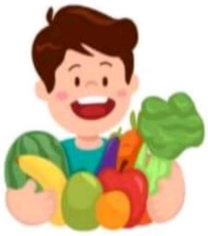

.....

3.Match the following.

1.

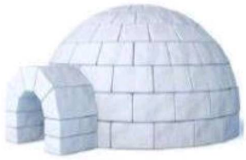

TENT

2.

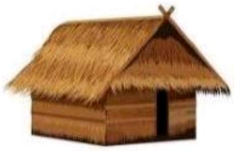

IGLOO

3.

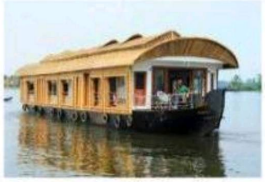

CARAVAN

4.

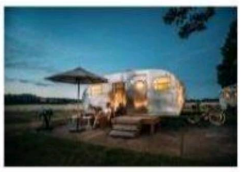

APARTMENT

5.

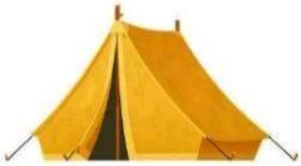

BUNGALOW

6.

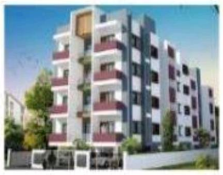

HOUSE BOAT

7.HUT

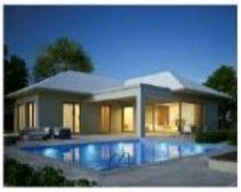

4.Choose the correct word and fill in blanks

Dress, trousers, blouse, skirt, jeans, shirt

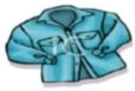

This is a _____ (t i h r s) .

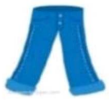

This is a pair of _____ (n e a s j)

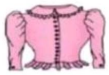

This is a _____ (s u b o l e).

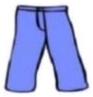

This is a pair of _____ (r u s e r o t

).

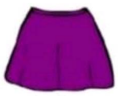

This is a _____ (t r k s i).

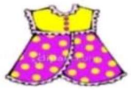

This is a _____ (s e s r d)

DELHI PUBLIC SCHOOL, DHANBAD

Hindi Monthly Assignment (October – 2023)

Name: _____ Class: 1 _____ R.No : ____

Q1.

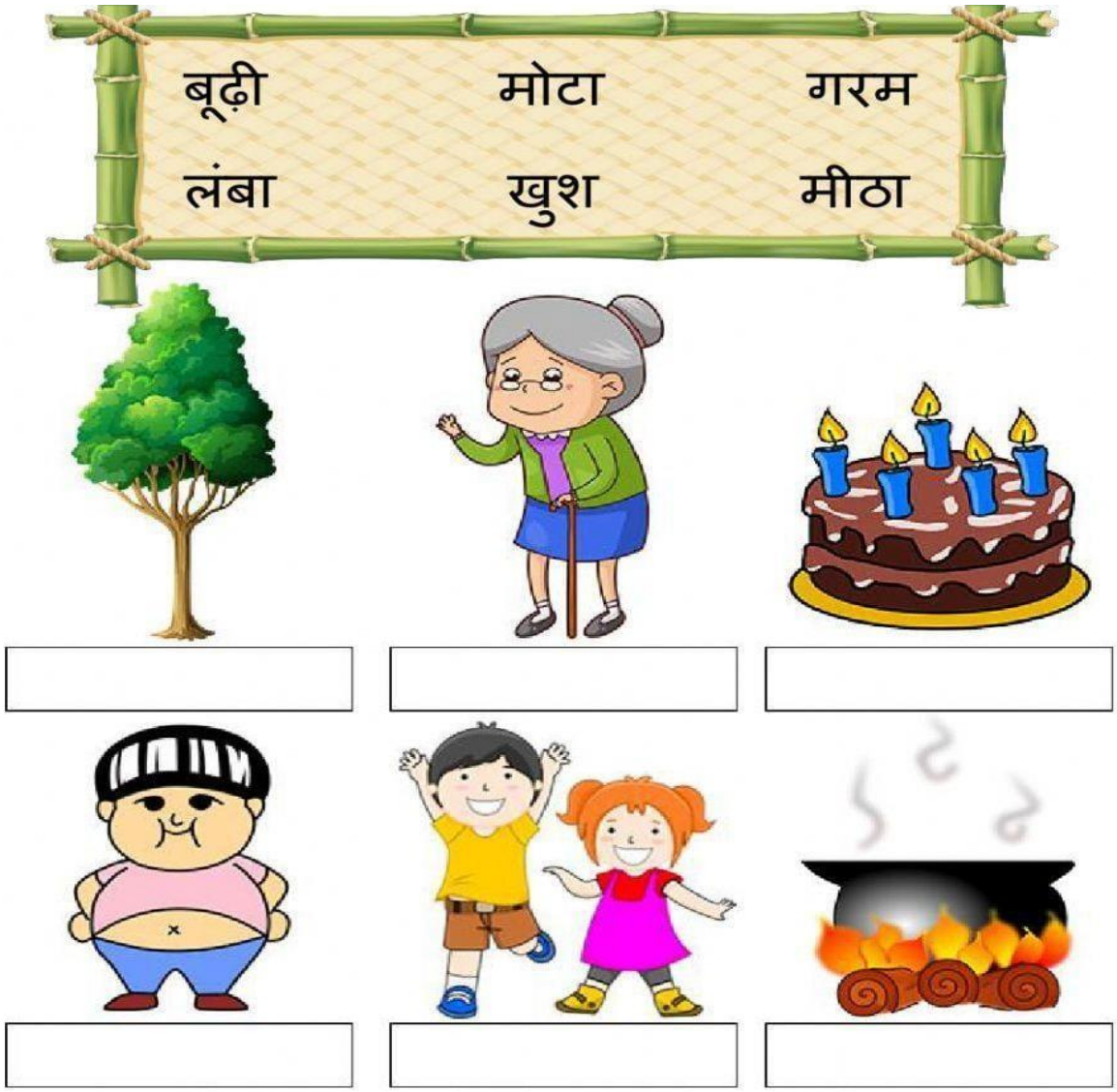

दिए गए चित्रों के लिए सही विशेषण शब्द चुनें –

Q2. मिलान करो -

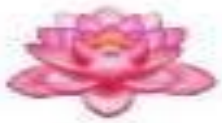

पंडित

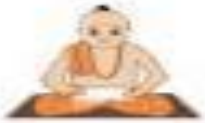

पंकज

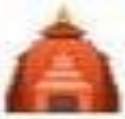

पंखा

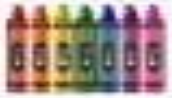

बंदर

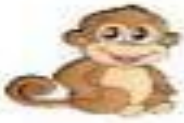

मंदिर

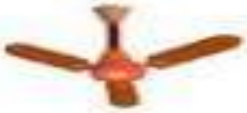

रंग

Q3. सही विशेषण चुनकर (✓) का निशान लगाओ –

क) बगीचे में लाल गुलाब खिले हैं। लाल गुलाब बगीचा

ख) मेरे पास चार पेंसिल हैं। पेंसिल चार पास

ग) जाओ, थोड़ा पानी ले आओ। पानी थोड़ा आओ

Q4. सही सर्वनाम शब्द चुनकर लिखो –

1. रवि ---------- (मेरा / उसने) दोस्त है।
2. ------ (वह / उसका) ठीक समय पर स्कूल जाता है।
3. अध्यापक ---------- (उसने / उसे) प्यार करते हैं।
4. -------- (उसके / वह) पिता इंजिनीयर हैं।
5. ---------- (मैं / उसकी) माँ डॉक्टर हैं।
6. --------- (उन्होंने / उसका) घर बहुत बड़ा है।
7. --------- (हम / तुम) कल दिल्ली जाएँगे।
8. अभी ---------- (मुझे / उसने) बाज़ार जाना है।
9. ------(उसका / मैं) सिनेमा देख रहा हूँ।
10. ------ (तुम / हम) क्या कर रहे हो?

Q5. सही शब्द पर ○ लगाओ –

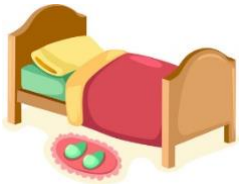

बिछौना खिलौना

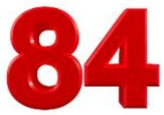

पौधा चौरासी

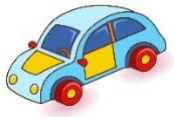

खिलौना नौकर

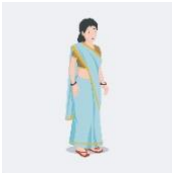

औरत नौका

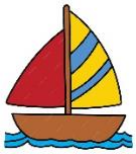

नौका बिछौना

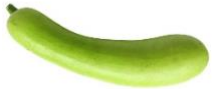

नौका लौकी