DELHI PUBLIC SCHOOL DHANBAD

CLASS I MONTHLY COMPUTER ASSIGNMENT (JANUARY2024)

Name ……. Sec……..

Look at these words related to lab manners. One letter is wrong in each word. Cross the wrong letter and rewrite the words correctly. (One has been done for you.)

1. gentli gently
2. streight _____
3. queuu _____
4. cere _____

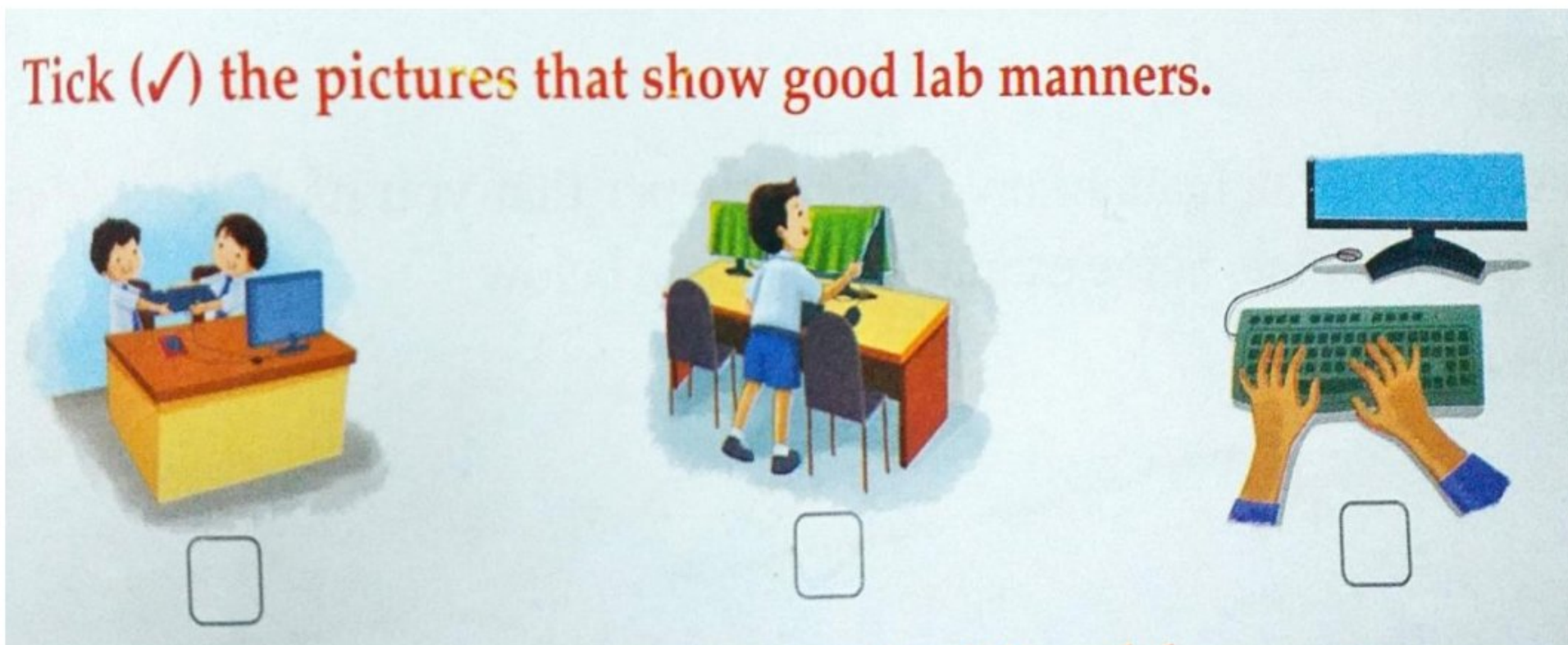

Tick (✓) the pictures that show good lab manners.

Scanned with CamScanner

Answer these questions.

1. Should we make noise in the computer lab?

2. What may happen if we sit too close to the monitor?

Color the smiley for the children who follow lab manners.

1. 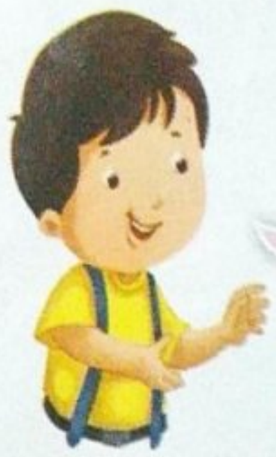

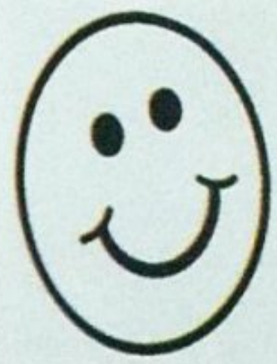

I type gently.

2. 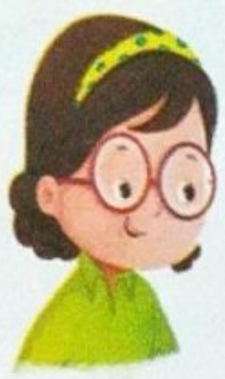

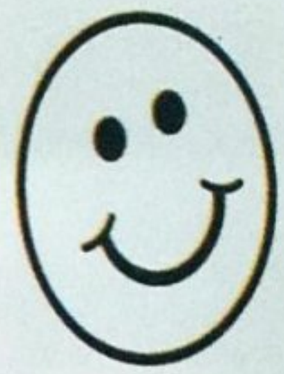

I press mouse buttons continuously.

3. 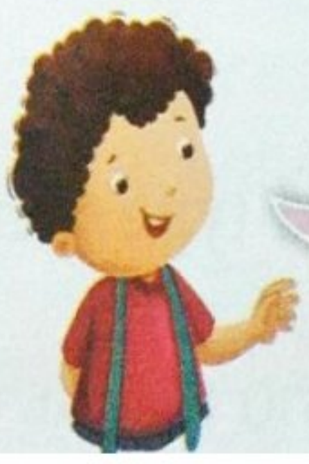

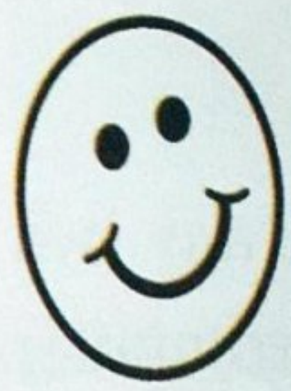

I do not like sharing my computer.

Scanned with CamScanner

Write T for true and F for false.

1. A computer mouse has only one button. ☐
2. We cannot press the left button of the mouse. ☐
3. The mouse pointer moves as we move the mouse. ☐
4. We keep our thumb on the left mouse button to hold it. ☐
5. The Start button is on the bottom right corner of the Desktop. ☐

Tick (✓) the actions you can do using a mouse.

double-click	☐	dance	☐	sleep	☐
click	☐	draw	☐	scroll	☐
hop	☐	right-click	☐	drag	☐

Scanned with CamScanner

Delhi Public School, Dhanbad.

English Assignment January 2024

Name _____ Class 1 Sec_____ Roll no. ____

1.

This | That | These | Those

DIRECTIONS: Complete each sentence with ***this***, ***that***, ***these***, or ***those***.

1. _____ is an orange. ➡ 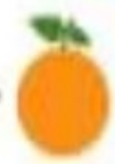

2. _____ are dogs. ➡ 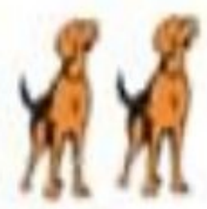

3. _____ is a frog. ➡ 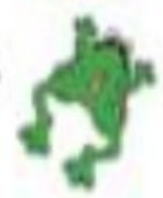

4. _____ are clocks. ➡ 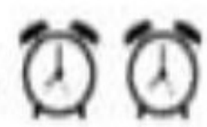

5. _____ is a tree. ➡ 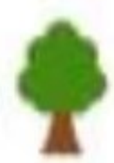

6. _____ are flowers. ➡ 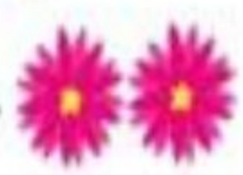

7. _____ is a cake. ➡ 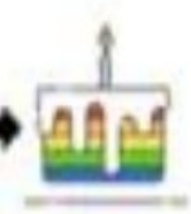

8. _____ are pens. ➡ 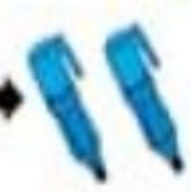

9. _____ is a robot. ➡ 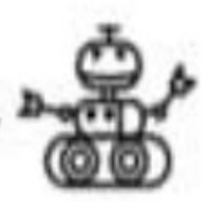

10. _____ is a lion. ➡ 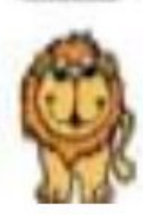

Scanned with CamScanner

2.

A. Complete each sentence with a pronoun:

1) _____ am learning a new language.
2) That book is mine, so please give it to _____.
3) John loves animals. _____ has a dog named 'Tiger'.
4) Olivia and I play tennis. Usually _____ plays on Sunday.
5) I asked Susan, 'Will _____ lay with me?'
6) _____ like to look for insects with their dad.
7) _____ always try to catch butterflies.
8) Their grandmother told _____ not to dig for worms.
9) John told me that _____ does not like caterpillars.
10) Do _____ like the smell of flowers?

B. Replace the underline words with the pronoun:

1) _____ My brother is tall.
2) _____ The butterfly was pretty.
3) _____ John and Sara are friends.
4) _____ My mother is a nurse.
5) _____ The giraffe is tall.

Scanned with CamScanner

3.

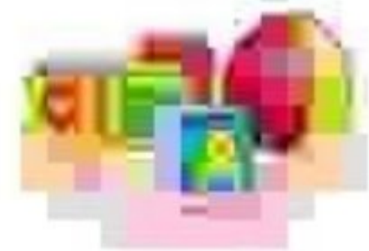

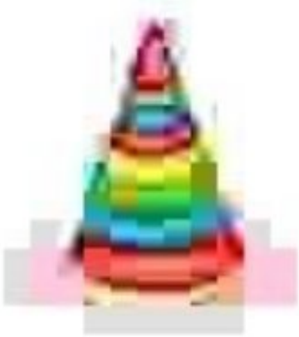

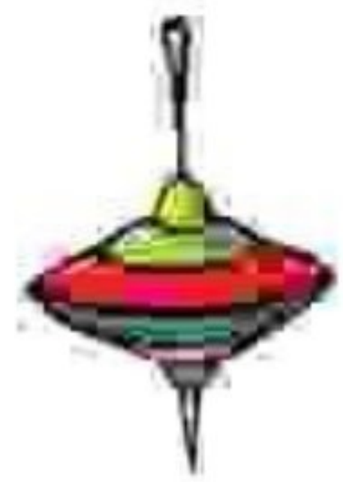

Complete the sentences using the word 'has' or 'have'::

1. I _____ a blue car.

2. My school _____ a swimming pool.

3. Anil and Arun _____ a pet dog.

4. You _____ a black shirt.

5. Mr. Roshan _____ a big house.

6. Sheena _____ a pink hat.

7. The elephant _____ a long trunk.

8. Birds _____ nests on the trees.

9. My sister _____ a red dress.

10. The trees _____ green leaves.

Scanned with CamScanner

4.

IN, ON OR UNDER

Fill in the blanks using the words given in brackets (In, On or Under).

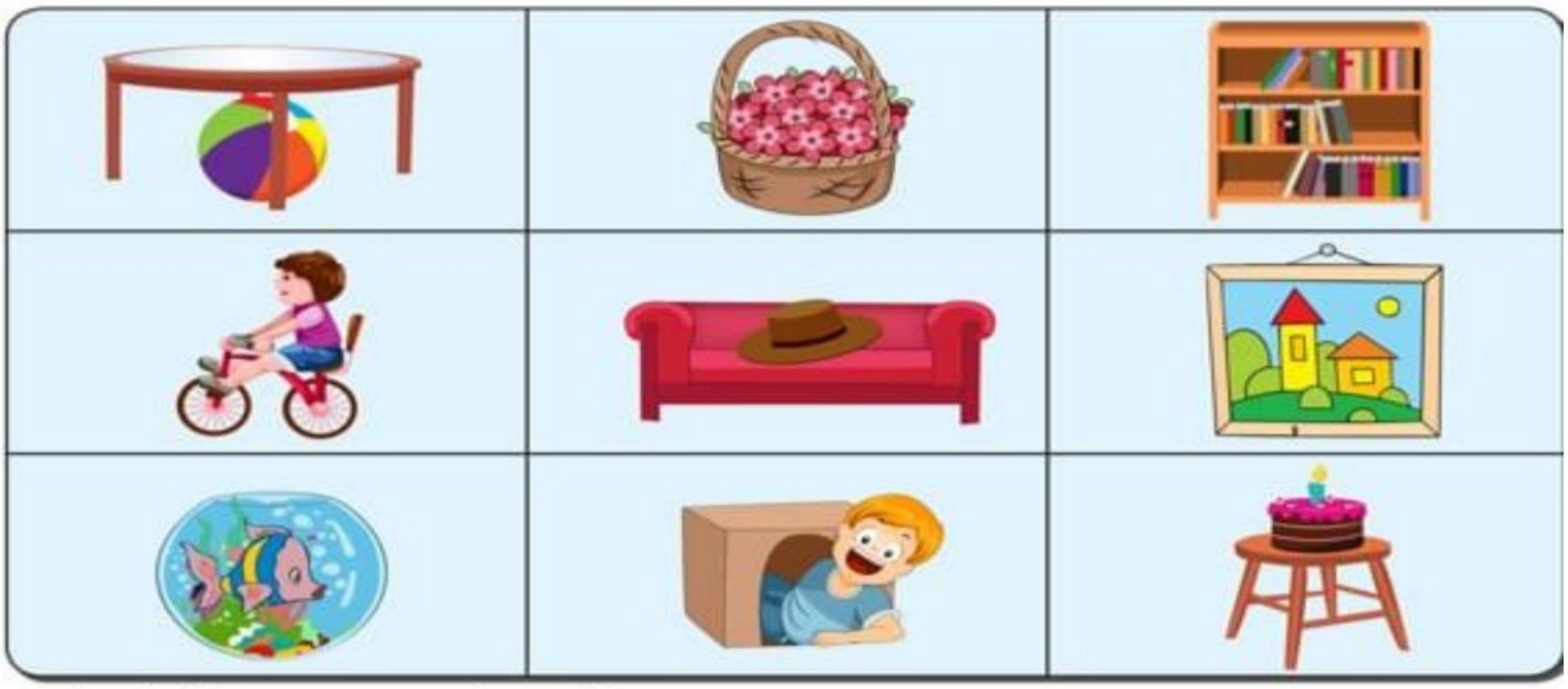

1. The ball is _____ the table. (in/on/under)
2. The boy is _____ the bicycle. (in/on/under)
3. The fish is _____ the bowl. (in/on/under)
4. The flowers are _____ the basket. (in/on/under)
5. The hat is _____ the sofa. (in/on/under)
6. The boy is _____ the box. (in/on/under)
7. The books are _____ the shelf. (in/on/under)
8. The frame is _____ the wall. (in/on/under)
9. The cake is _____ the table. (in/on/under)

Scanned with CamScanner

DELHI PUBLIC SCHOOL, DHANBAD

EVS Assignment, January 2023-24

Name_____ Class 1 Sec__ Roll no__

1. Read the description and tick the correct Answer.

1 This season has the longest days. It is hot. Everything is green.

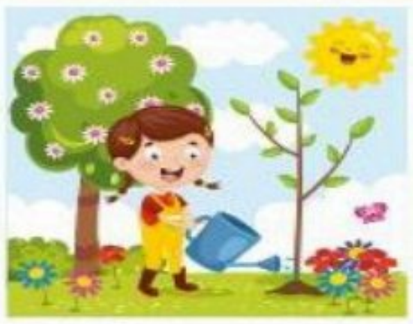

Spring ☐

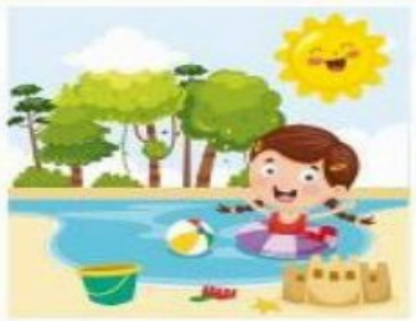

Summer ☐

2 This season has the longest nights. It is cold. Some animals fall asleep.

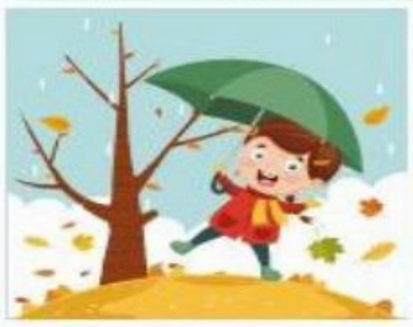

autumn ☐

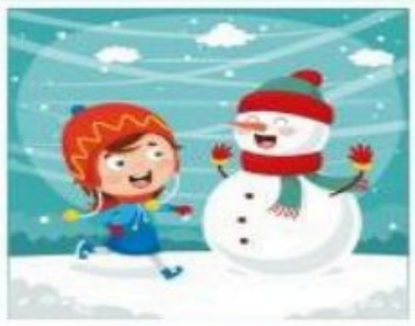

winter ☐

3 Leaves on trees turn yellow, orange, and red. Animals collect food for winter.

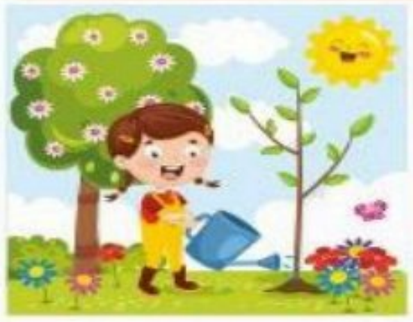

Spring ☐

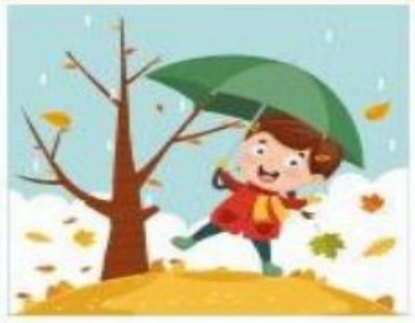

autumn ☐

4 It gets sunnier and warmer. Birds build their nests. All is in bloom.

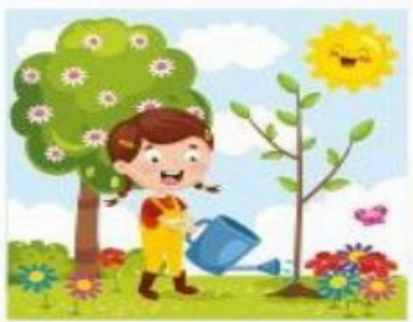

Spring ☐

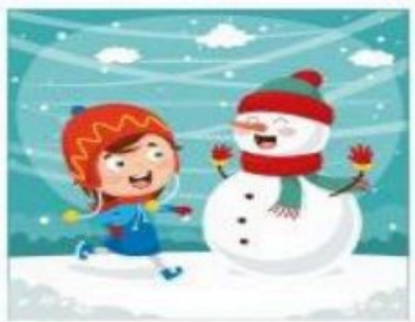

winter ☐

Scanned with CamScanner

2.

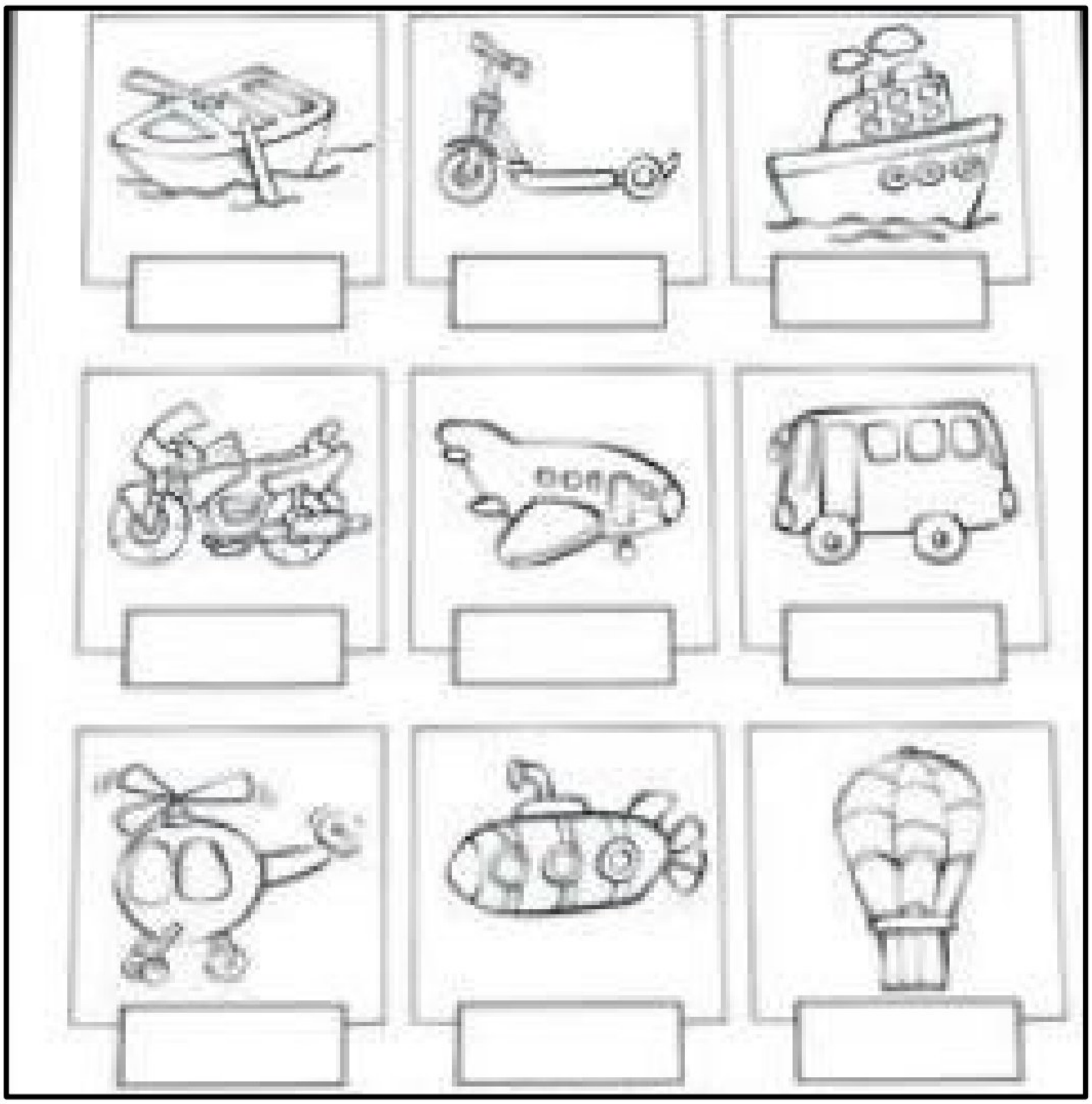

Colour the transport pictures. Where do they move ?

Write air, water or land below it.

Scanned with CamScanner

3. Name the transport.

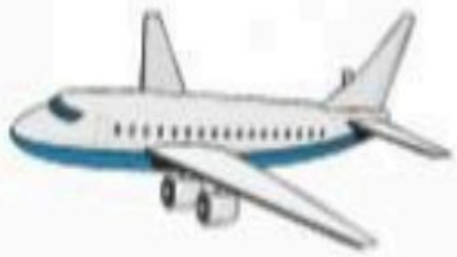

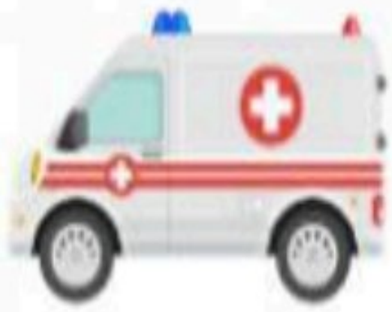

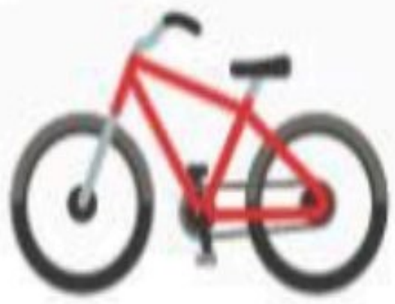

a. _____ b. _____ c. _____

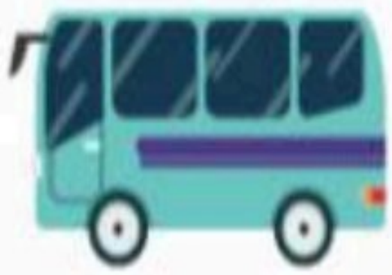

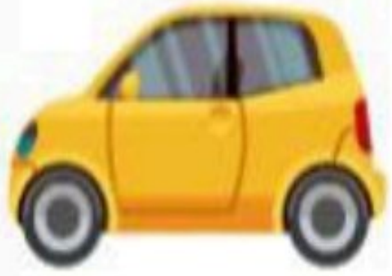

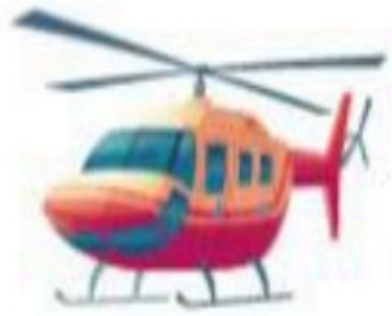

d. _____ e. _____ f. _____

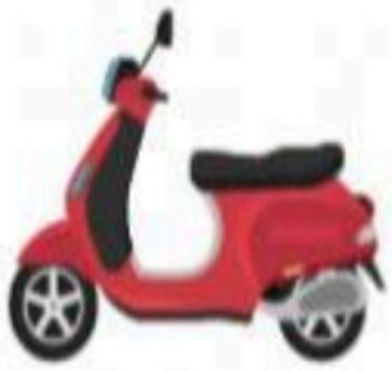

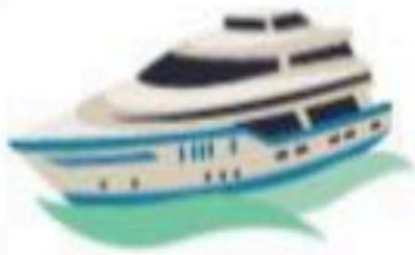

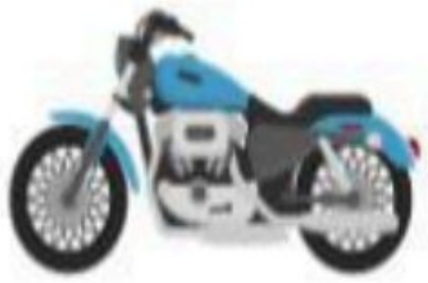

g. _____ h. _____ i. _____

Scanned with CamScanner

4. Complete the dialogues with the words from the box.

television	computer	magazine	radio	cellphone
newspaper	telephone	letter	fax machine	notebook

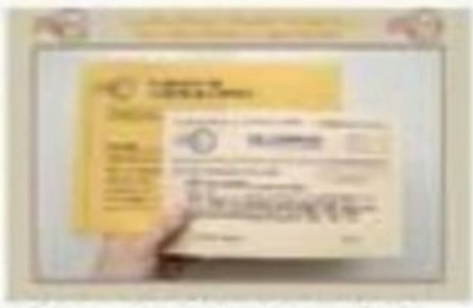

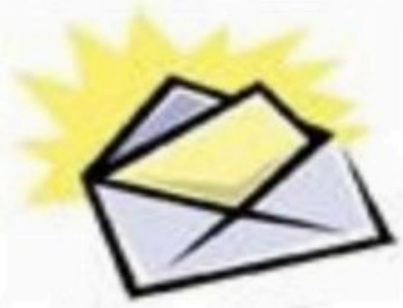

Dina : What is it?
Voni : It is telegram

1.

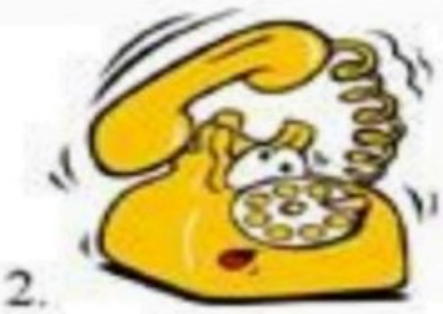

Lisa : What is it?
Adi : It is .....

2.

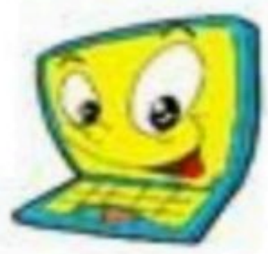

John : What is it?
Tika : It is .....

3.

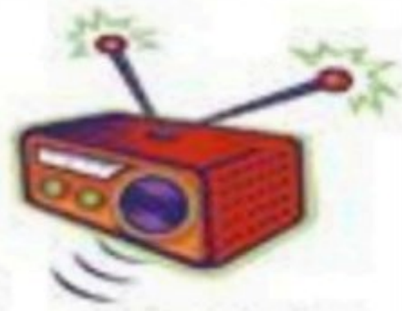

Ica : What is it?
Eni : It is .....

4.

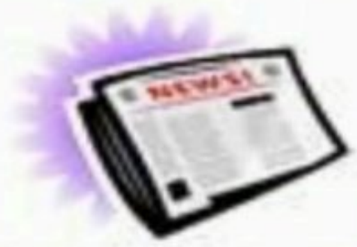

Nina : What is it?
Joko : It is .....

5.

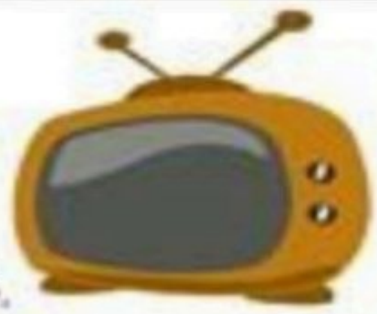

Ana : What is it?
Ani : It is .....

6.

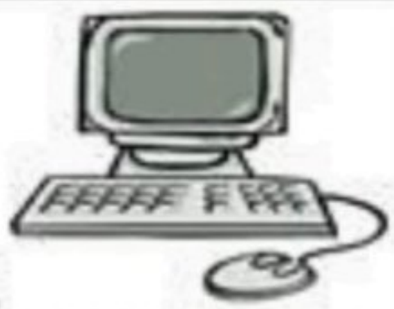

Ria : What is it?
Edo : It is .....

7.

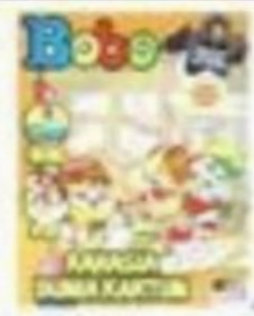

Miki : What is it?
Mini : It is .....

8.

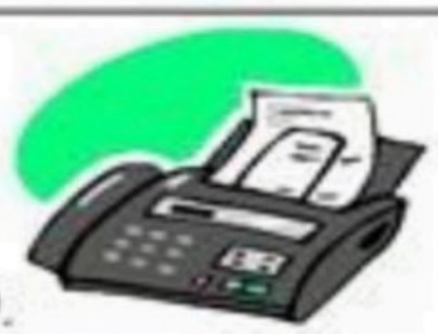

Feli : What is it?
Isal : It is .....

9.

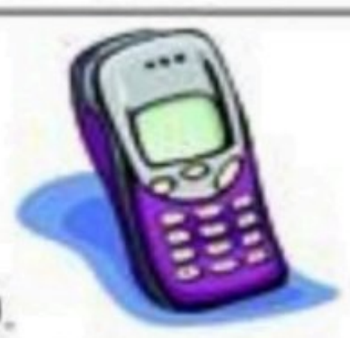

Yuli : What is it?
Nani : It is .....

10.

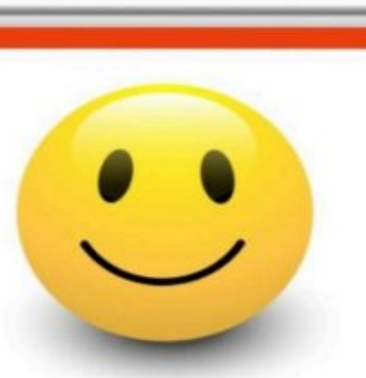

Billy : What is it?
Nunu : It is .....

Scanned with CamScanner

5.

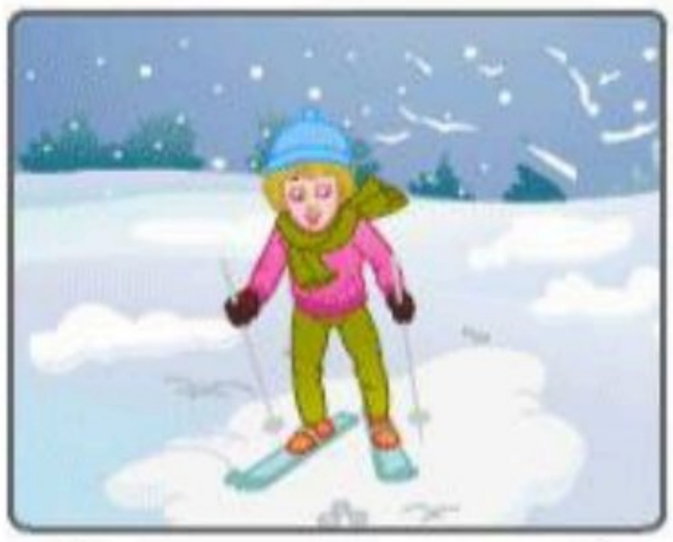

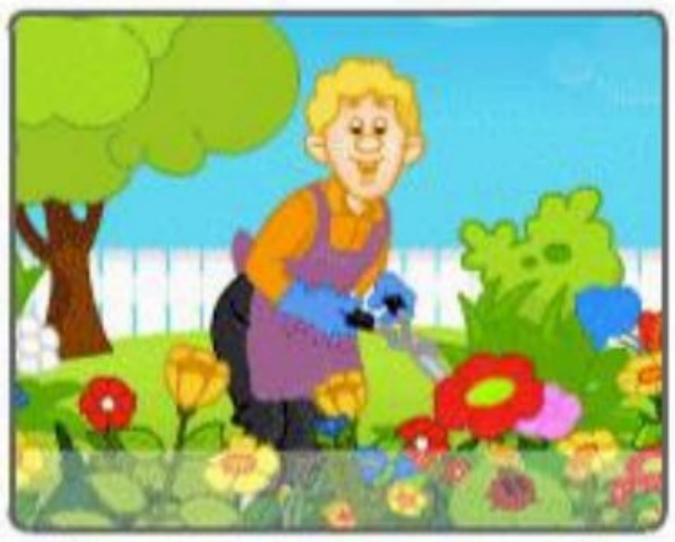

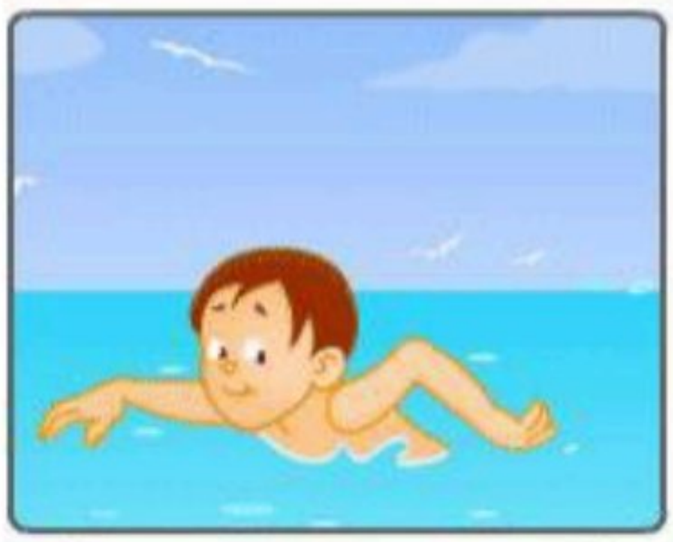

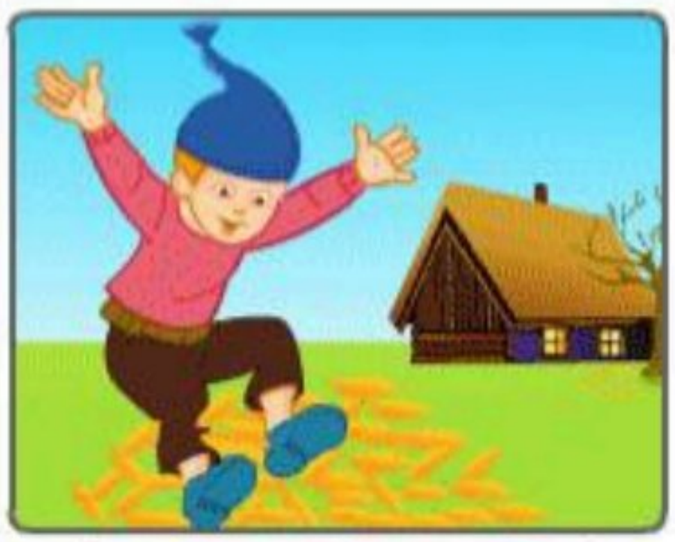

Choose the correct word from the box and write under the picture.

Spring Summer Autumn Winter

Scanned with CamScanner

6.Match the pictures of each means of transport to its name.

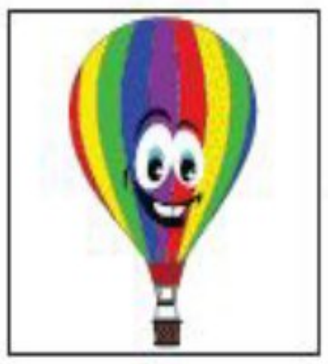

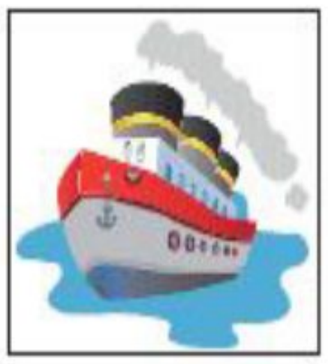

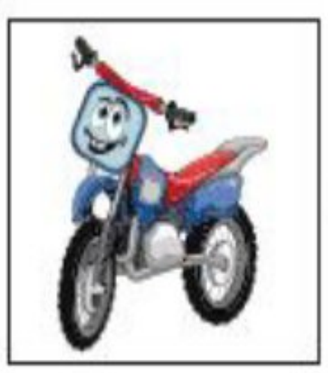

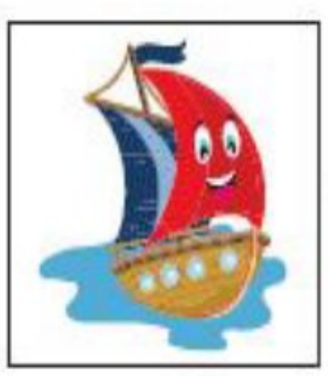

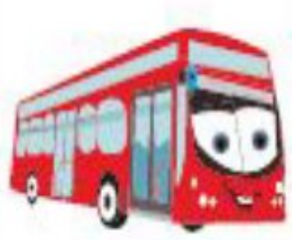

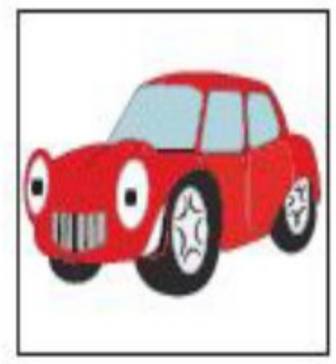

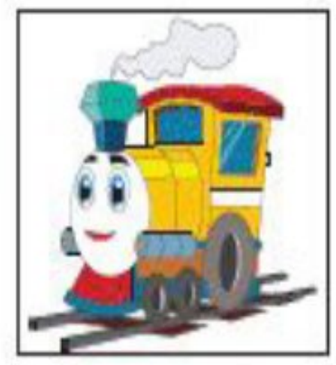

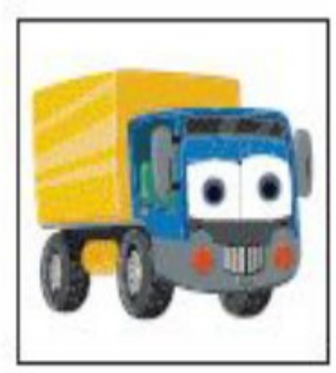

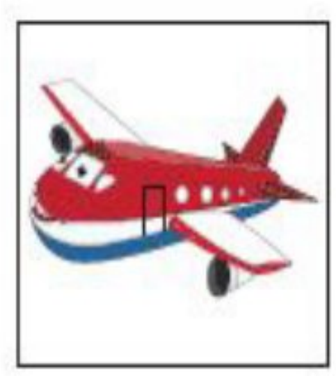

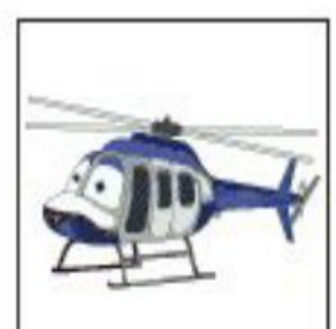

train

airplane

boat

hot-air balloon

motorbike

helicopter

ship

truck

bus

car

Scanned with CamScanner

DELHI PUBLIC SCHOOL, DHANBAD

Hindi Monthly Assignment (January' 2024-25)

Name : …… Class : 1……. Roll No : ……

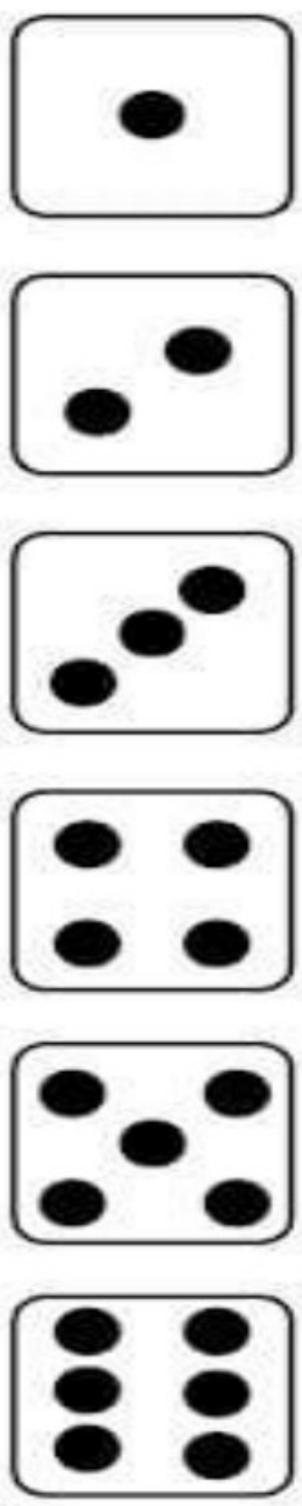

प्र 1. मिलान करो -

५

४

२

१

३

Scanned with CamScanner

प्र 2. कविता की पंक्तियाँ पूरी करो –

[शीश पर्वत प्रार्थना सूरज]

आओ सब मिल करें _____,

हाथ जोड़ हम _____ झुकाएँ |

_____, चंदा, _____, तारे,

इनके जैसे हम बन जाएँ।

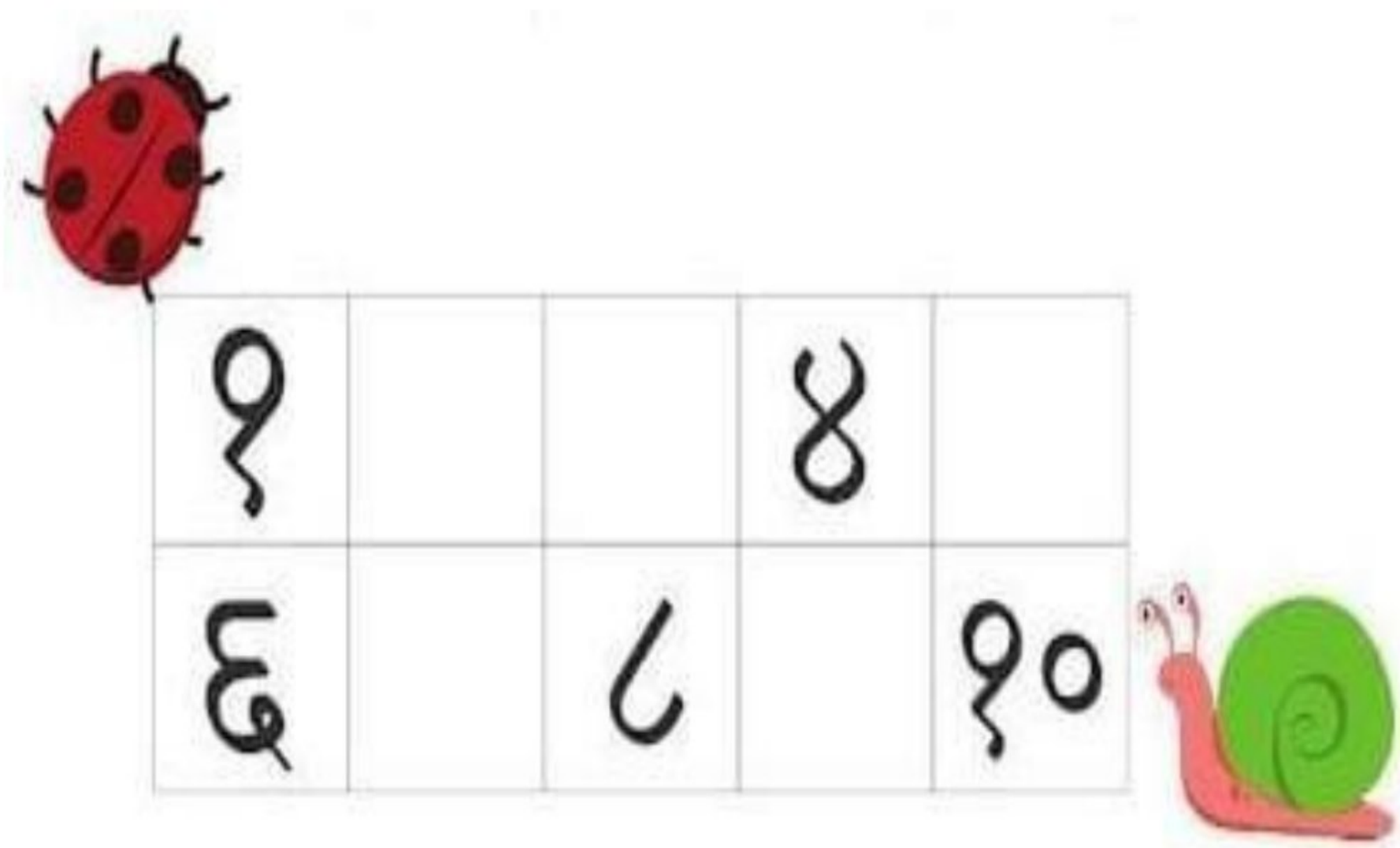

प्र 3. गुम संख्या लिखें –

Scanned with CamScanner

प्र 4. दिए गए चित्रों के विलोम शब्द लिखो –

गरमी	बाहर	आसमान	शाम
कड़वा	पुराना	कल	उधर
उदास	रात	सूखा	जाना

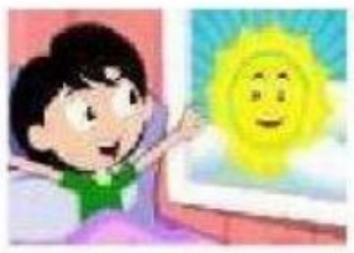 सुबह	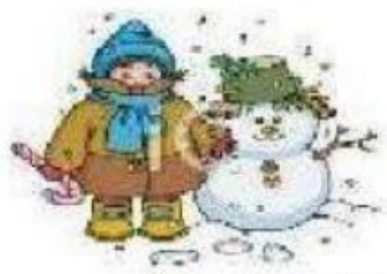 सरदी	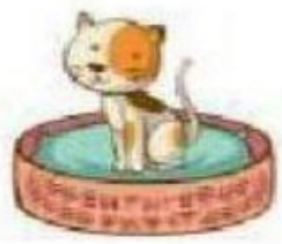 भीतर
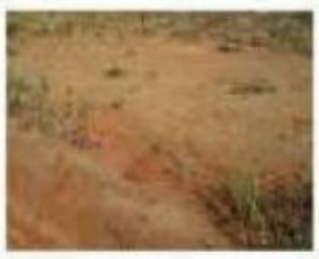 धरती	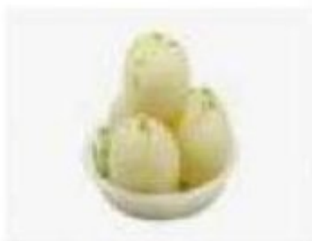 मीठा	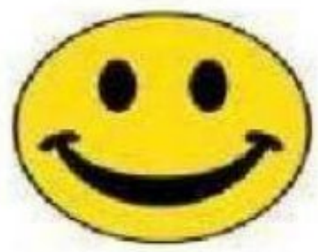 खुश
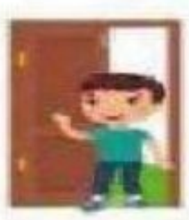 आना	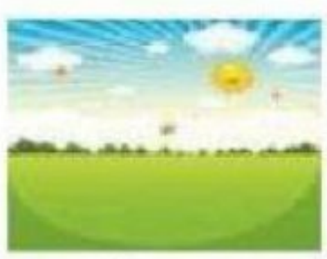 दिन	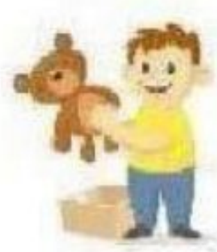 नया

Scanned with CamScanner

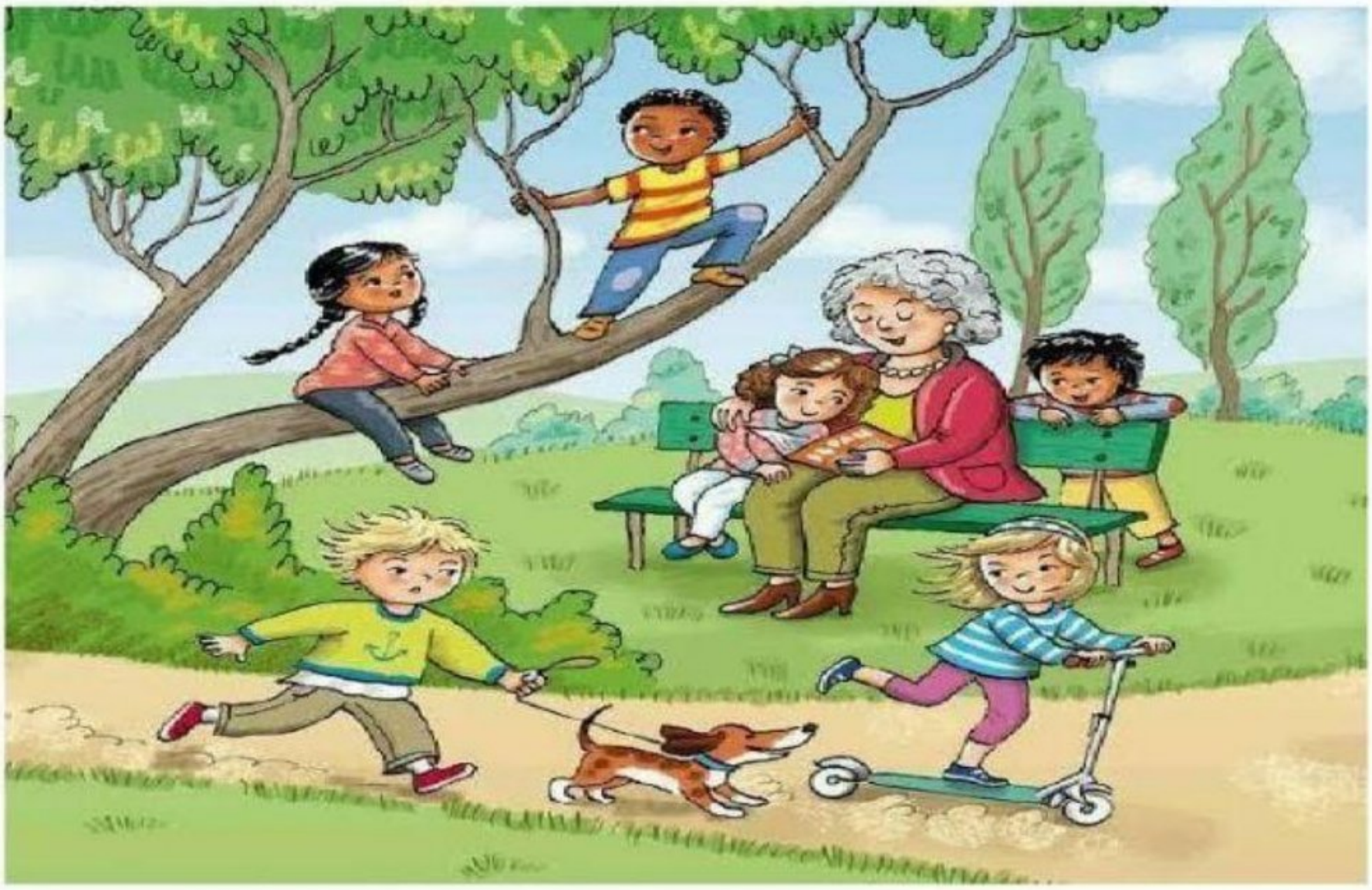

प्र 5. दिए गए चित्र के अनुसार रिक्त स्थान भरो -

कहानी , पेड़ , हरियाली , बच्चे , बगीचे

1. यह _____का चित्र है ।

2. बगीचे में _____खेल रहे हैं ।

3. दो बच्चे _____पर बैठे हैं ।

4. माँ रीना को _____सुना रही है ।

5. बगीचे में _____ है ।

Scanned with CamScanner

Delhi Public School, Dhanbad

Maths Assignment, January (2023-24)

Name: …….. **Class- 1** **Sec: ……**

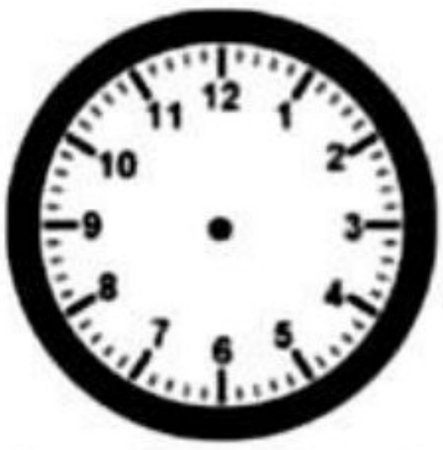

QA) Draw hands on the clock face to show the time.

6:00

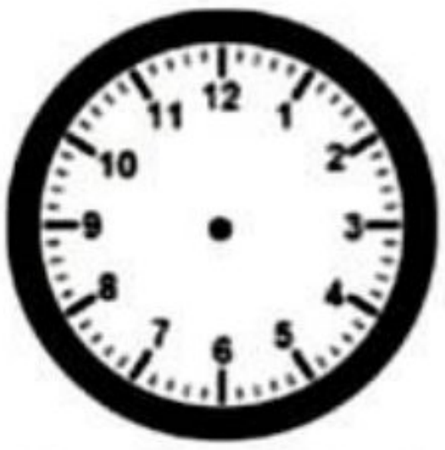

2:00

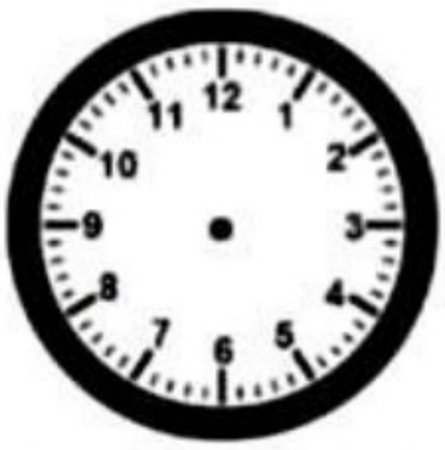

7:00

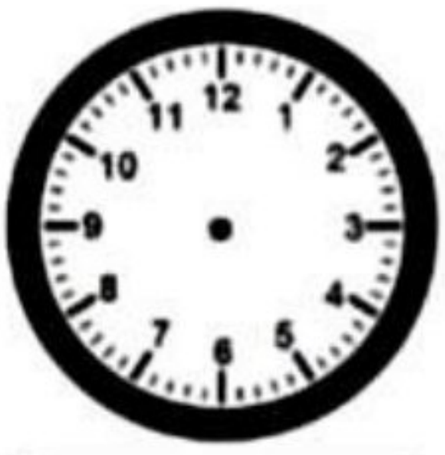

1:00

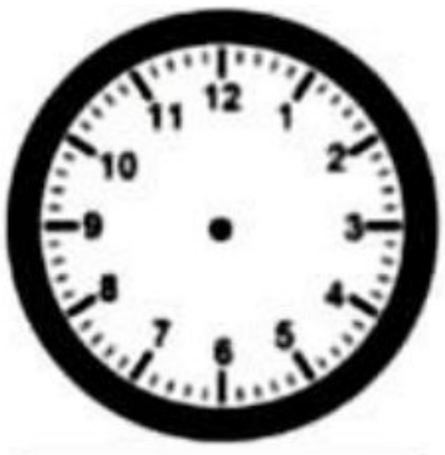

8:00

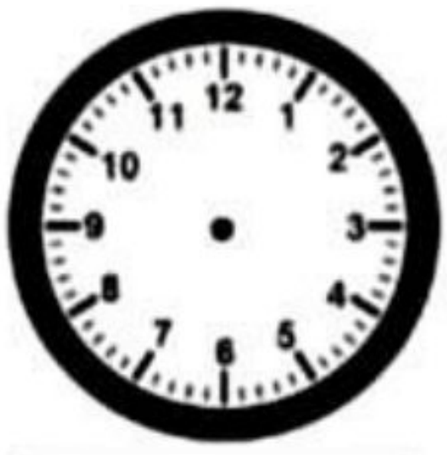

10:00

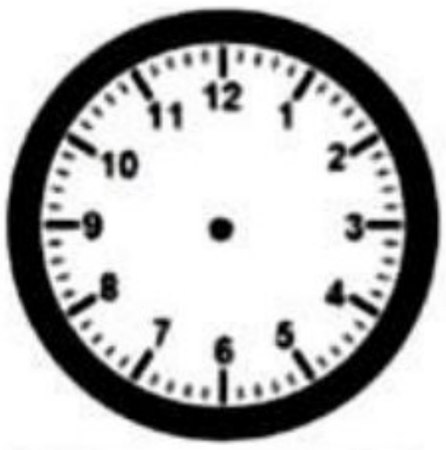

3:00

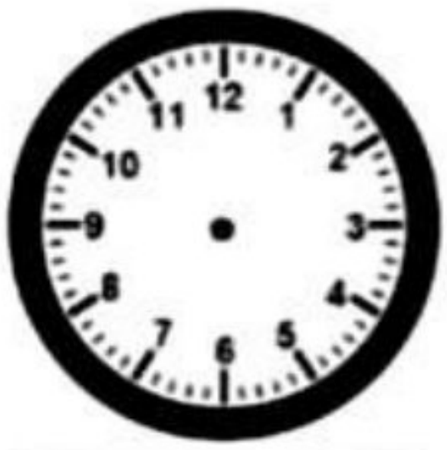

5:00

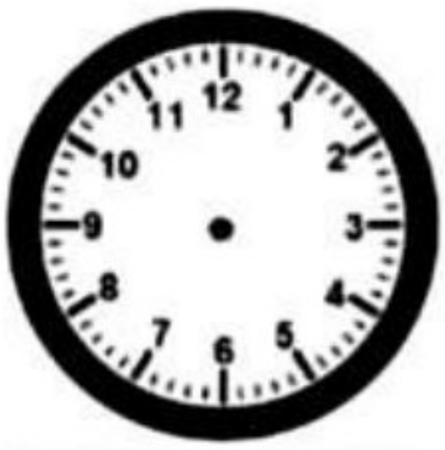

4:00

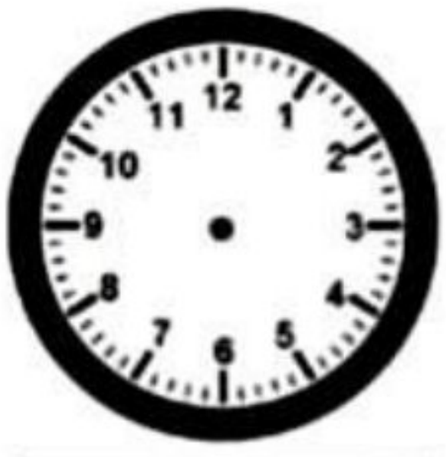

11:00

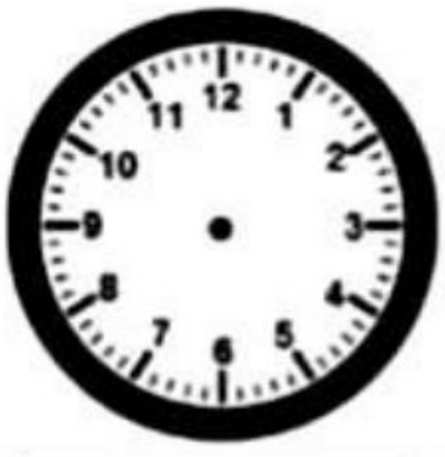

12:00

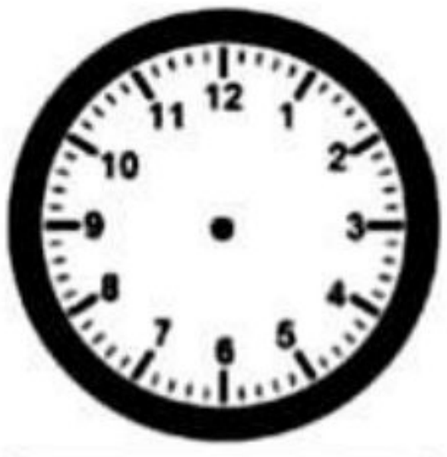

9:00

Scanned with CamScanner

QB) Look at the position of the hands in each clock and answer the questions.

1

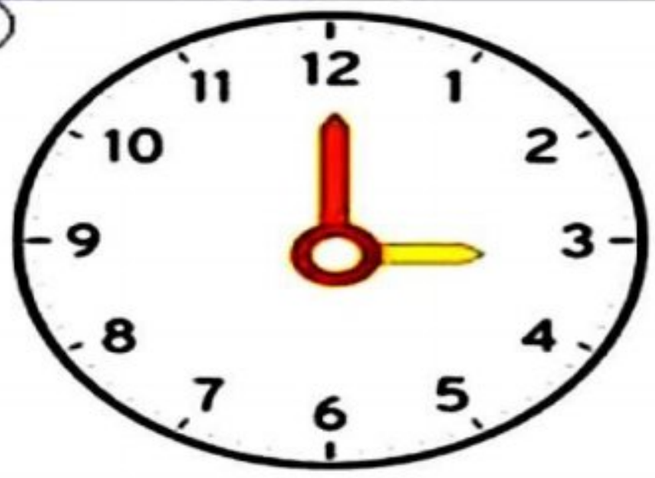

Hour hand is at

Minute hand is at

2

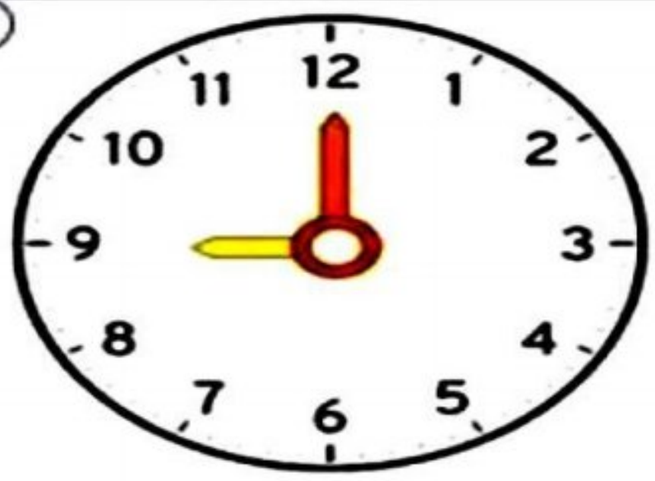

Hour hand is at

Minute hand is at

3

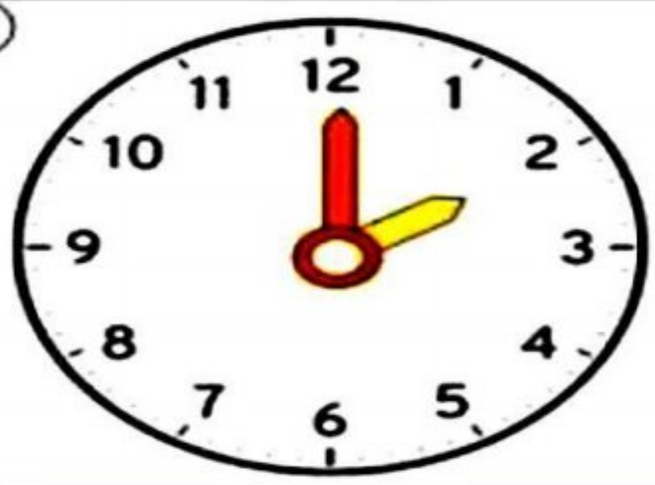

Hour hand is at

Minute hand is at

QC)

April 2020

Sunday	Monday	Tuesday	Wednesday	Thursday	Friday	Saturday
			1	2	3	4
5	6	7	8	9	10	11
12	13	14	15	16	17	18
19	20	21	22	23	24	25
26	27	28	29	30		

Look at the Calendar above and answer the questions:

Scanned with CamScanner

The birthday party is on _____. Monday Sunday Saturday	Which date did you have ice cream? 22 30 2
Art is on _____. Friday Wednesday Saturday	When did you go to the beach? 19 29 9
The 30th of April is on _____. Tuesday Thursday Wednesday	When did you go to the food store? Tuesday Thursday Saturday

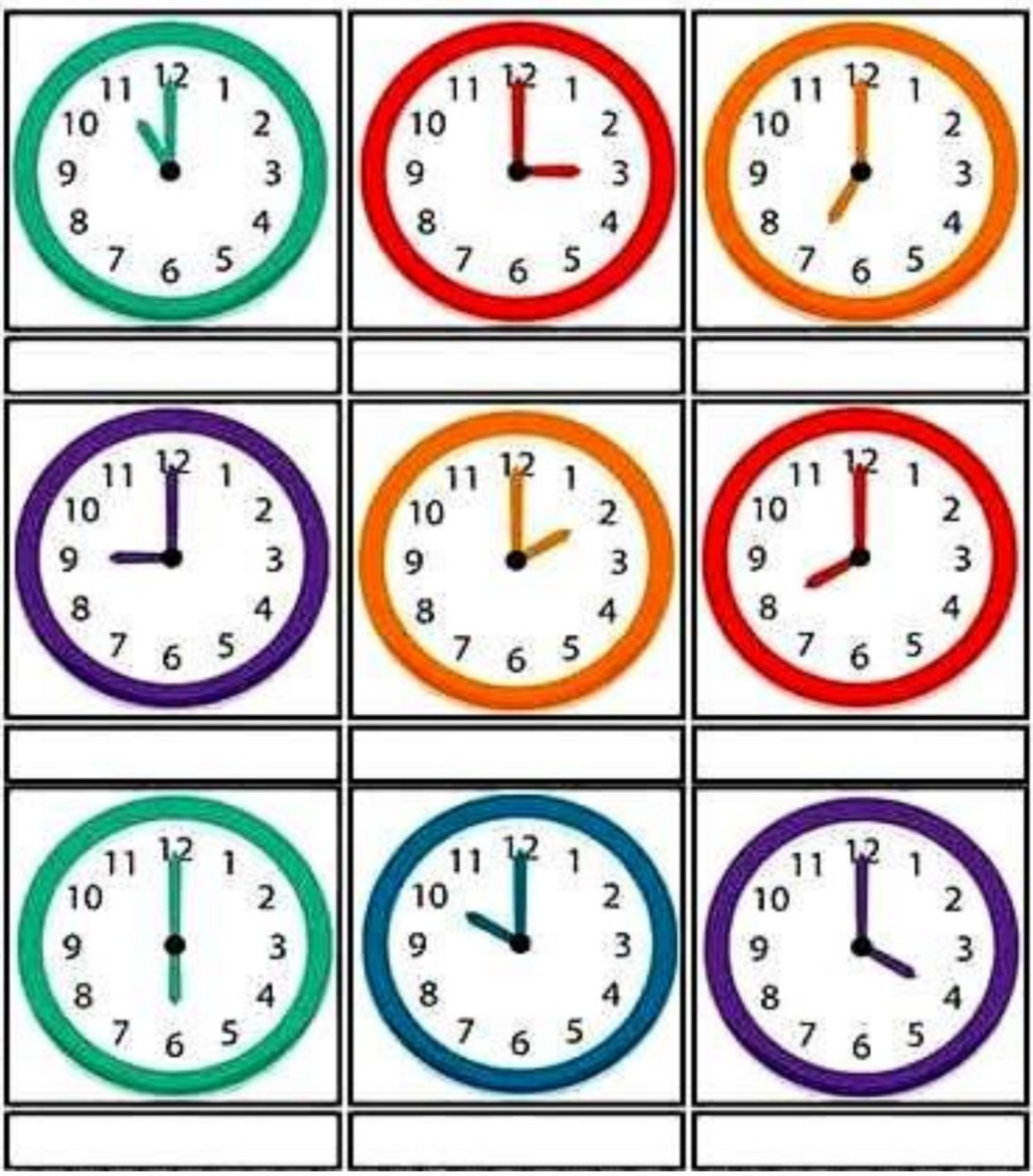

QD) Write the time as shown in the clocks given below:

Scanned with CamScanner

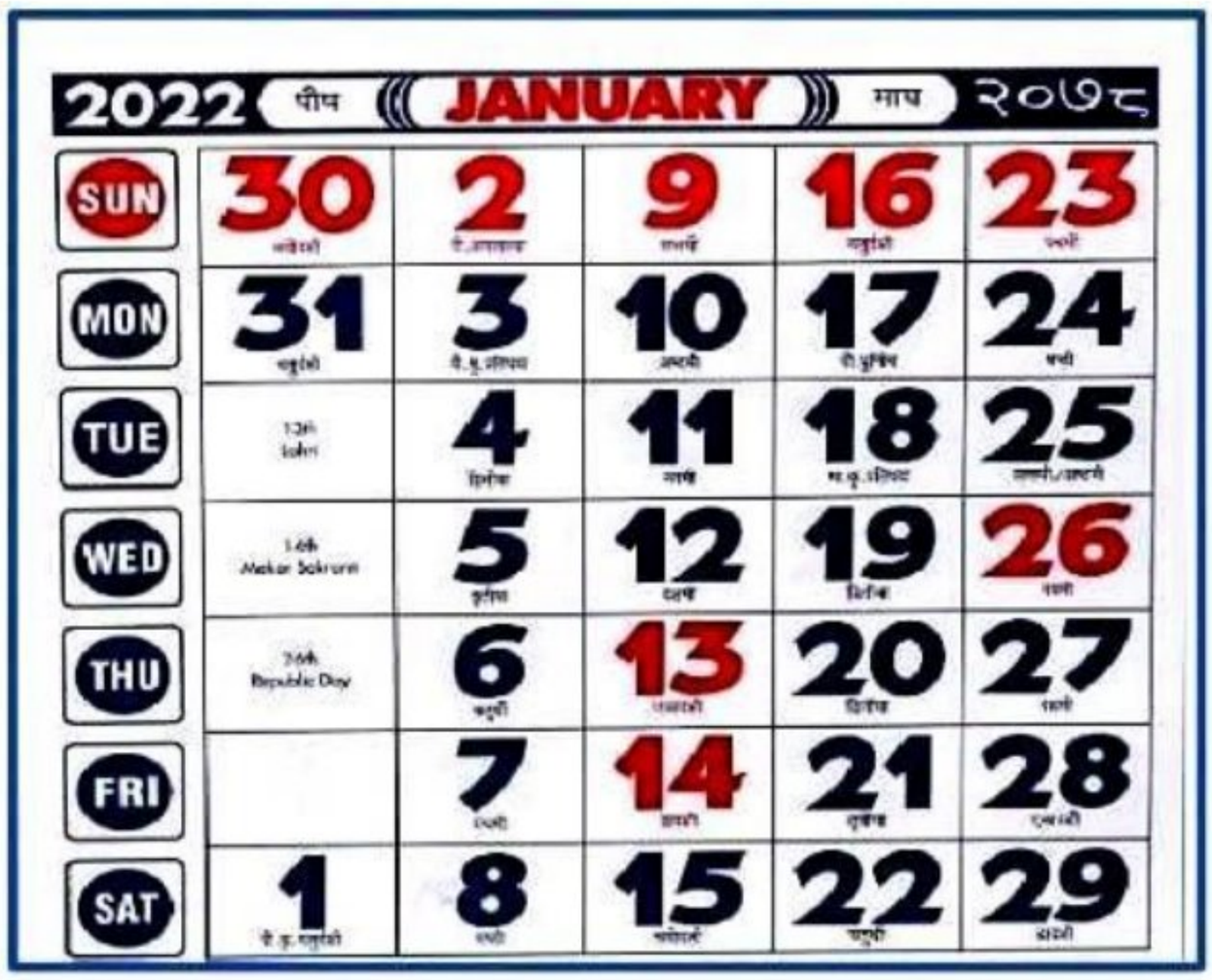

QE) Look at the calendar and answer the questions:

2022	पौष	JANUARY	माघ	२०७८		
SUN	30	2	9	16	23	
MON	31	3	10	17	24	
TUE		4	11	18	25	
WED	14th Makar Sakranti	5	12	19	26	
THU	26th Republic Day	6	13	20	27	
FRI		7	14	21	28	
SAT	1	8	15	22	29	

1. What is the month of this calendar? [ ]

2. What is the year in the calendar. [ ]

3. Republic Day is on which day of this month? [ ]

4. How many Sundays are there in the month? [ ]

5. There are [ ] weeks and [ ] days in this month.

6. 21st is on the [ ] week of the month.

7. Name the last day of the month. [ ]

8. There are [ ] Thursdays in this month.

9. Write the dates of Saturdays of this month. [ ]

10. 7th, 14th, 21st and 28th are the dates of which days of this month

[ ]

----------XX----------

Scanned with CamScanner